AQA

Please write clearly in block capitals.

Centre number | | | | | |  Candidate number | | | | |

Surname _____

Forename(s) _____

Candidate signature _____
I declare this is my own work.

# A-level
# PHYSICS

## Paper 3
## Section B Astrophysics

Time allowed: The total time for both sections of this paper is 2 hours. You are advised to spend approximately 50 minutes on this section.

**Materials**

For this paper you must have:
- a pencil and a ruler
- a scientific calculator
- a Data and Formulae Booklet
- a protractor.

**Instructions**
- Use black ink or black ball-point pen.
- Fill in the boxes at the top of this page.
- Answer **all** questions.
- You must answer the questions in the spaces provided. Do not write outside the box around each page or on blank pages.
- If you need extra space for your answer(s), use the lined pages at the end of this book. Write the question number against your answer(s).
- Do all rough work in this book. Cross through any work you do not want to be marked.
- Show all your working.

**Information**
- The marks for questions are shown in brackets.
- The maximum mark for this paper is 35.
- You are expected to use a scientific calculator where appropriate.
- A Data and Formulae Booklet is provided as a loose insert.

| For Examiner's Use | |
|---|---|
| Question | Mark |
| 1 | |
| 2 | |
| 3 | |
| 4 | |
| **TOTAL** | |

Do not write outside the box

## Section B

Answer **all** questions in this section.

**0 1 . 1** Draw a ray diagram to show how a converging lens can cause spherical aberration.

**[1 mark]**

principal axis

**0 1 . 2** Draw a labelled ray diagram for an astronomical refracting telescope in normal adjustment.

Show **three** non-axial rays passing through both lenses.
Label the principal foci of the lenses.

**[3 marks]**

principal axis

Do not write outside the box

**0 1 . 3** The James Lick telescope is an astronomical refracting telescope.
When in normal adjustment, the distance between the lenses of the telescope is $17.4\ \mathrm{m}$ and the angular magnification is $750$

Calculate the focal length of the eyepiece lens.

**[2 marks]**

focal length = _____ m

**0 1 . 4** The James Lick telescope can be used to identify binary stars.

Two techniques are available using this telescope:
- using a processed image from a CCD, and
- direct observation using the naked eye.

Compare the use of a CCD with the use of the naked eye to observe binary stars with this telescope.

**[3 marks]**

_____

_____

_____

_____

_____

_____

_____

_____

_____

_____

9

Do not write outside the box

**There are no questions printed on this page**

**DO NOT WRITE ON THIS PAGE**
**ANSWER IN THE SPACES PROVIDED**

Do not write outside the box

**0 2**

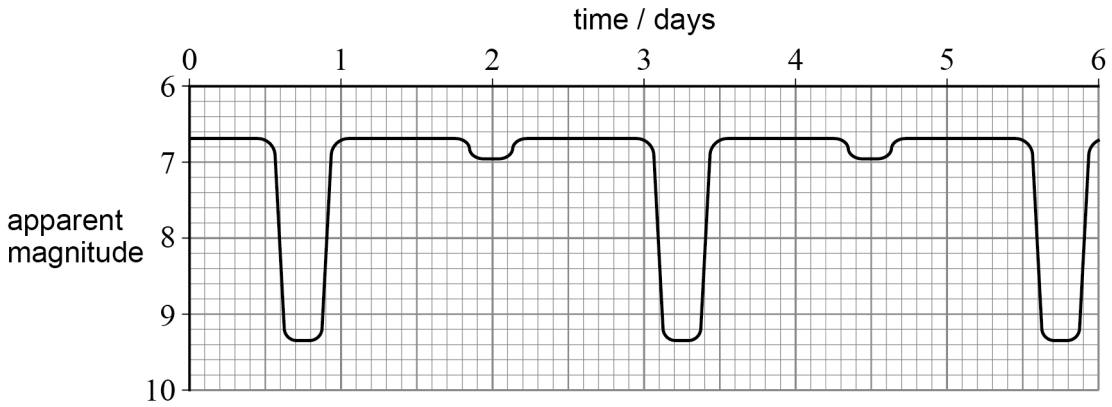

**Figure 1**

U Cephei is an eclipsing binary system consisting of two stars that orbit their common centre of mass.
The primary star is class B; the secondary star is class G.

**Figure 1** shows the variation of apparent magnitude of U Cephei with time as observed from Earth.

**0 2 . 1** Explain the shape of the graph in **Figure 1**.

**[2 marks]**

_____

_____

_____

_____

_____

_____

**Question 2 continues on the next page**

Do not write outside the box

A particular spectral line has a wavelength of 486.136 nm when measured from a source in the laboratory.
This line is also present in the absorption spectrum of the primary star of U Cephei.
When observed from Earth, the wavelength of the primary star's absorption line varies as shown in **Table 1**.

**Table 1**

| | **Wavelength / nm** |
|---|---|
| maximum value | 486.498 |
| minimum value | 485.672 |

**0 2 . 2** State why the average of the values in **Table 1** is different from the laboratory value.
**[1 mark]**

_____

_____

**0 2 . 3** Show that the orbital speed of the primary star is about $250\ \mathrm{km\ s^{-1}}$.
**[3 marks]**

Do not write outside the box

**0 2 . 4** Calculate the orbital radius of the primary star.

**[2 marks]**

orbital radius = _____ m

**0 2 . 5** Which absorption lines would be most prominent in the spectrum of the primary star? Tick (✓) **one** box.

**[1 mark]**

hydrogen ☐

hydrogen and helium ☐

ionised metals ☐

neutral metals ☐

**0 2 . 6** A different eclipsing binary star system is thought to consist of a white dwarf star and a neutron star.

Discuss how astronomers could confirm this.

**[2 marks]**

_____

_____

_____

_____

_____

_____

_____

11

Do not write outside the box

**0 3** 3C 273 was the first quasar to be discovered.
IC 1101 is one of the largest galaxies known.
**Table 2** shows some information about these objects.

**Table 2**

| | **Absolute magnitude** | **Apparent magnitude** | **Distance / Mpc** |
|---|---|---|---|
| quasar 3C 273 | **X** | 12.8 | 760 |
| galaxy IC 1101 | −22.8 | 14.7 | 320 |

**0 3 . 1** State the property of the quasar that led to its discovery.

**[1 mark]**

_____

**0 3 . 2** Show that the absolute magnitude **X** of quasar 3C 273 is about −27

**[2 marks]**

Do not write outside the box

**0 3 . 3** Assume that the quasar and the galaxy are both viewed from the same distance.

Explain which would be the brighter object.

Go on to calculate the ratio $\frac{\text{brightness of brighter object}}{\text{brightness of dimmer object}}$.

**[3 marks]**

ratio = _____

**0 3 . 4** The black hole at the centre of IC $1101$ has a mass of $7.1 \times 10^{11}\ M_S$ where $M_S$ is the mass of the Sun.

Calculate the average density within the event horizon of the black hole.

**[3 marks]**

average density = _____ $\text{kg m}^{-3}$

9

Do not write outside the box

**0 4**

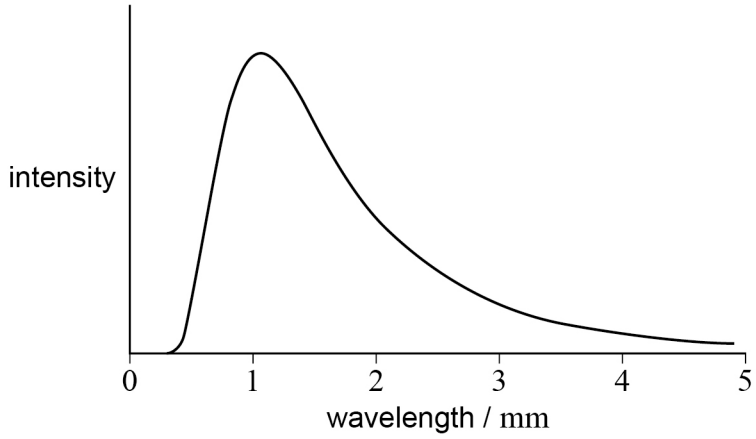

**Figure 2**

In the middle of the 20th century, there were two competing theories of the Universe. In 1964, electromagnetic radiation was observed coming from all directions in space. **Figure 2** shows the distribution of this radiation as observed from Earth.

The graph provides evidence for one of these theories of the Universe.

Discuss the main features of this theory of the Universe.

In your answer, you should include:
- the main predictions and evidence for the theory, and
- a suitable calculation.

**[6 marks]**

*Do not write outside the box*

**END OF QUESTIONS**

6

Do not write outside the box

**There are no questions printed on this page**

**DO NOT WRITE ON THIS PAGE**
**ANSWER IN THE SPACES PROVIDED**

*Do not write outside the box*

| Question number | **Additional page, if required.**<br>**Write the question numbers in the left-hand margin.** |
|---|---|
| | |

*Do not write outside the box*

| Question number | **Additional page, if required.**<br>**Write the question numbers in the left-hand margin.** |
|---|---|
| | |

*Do not write outside the box*

| Question number | **Additional page, if required.**<br>**Write the question numbers in the left-hand margin.** |
|---|---|
| | |

Do not write outside the box

**There are no questions printed on this page**

**DO NOT WRITE ON THIS PAGE**
**ANSWER IN THE SPACES PROVIDED**

**Copyright information**

For confidentiality purposes, all acknowledgements of third-party copyright material are published in a separate booklet. This booklet is published after each live examination series and is available for free download from www.aqa.org.uk.

Permission to reproduce all copyright material has been applied for. In some cases, efforts to contact copyright-holders may have been unsuccessful and AQA will be happy to rectify any omissions of acknowledgements. If you have any queries please contact the Copyright Team.

Copyright © 2022 AQA and its licensors. All rights reserved.